KEY STAGE 2 ASSESSMENT WEEK

Monday 13th - Thursday 16th May 2024

There are some old SATs papers at the front so please feel free to have a look whilst you are waiting.

What do SATs show?

- how your child is progressing, compared to children the same age nationally.

- Questions are to test children on key learning from Years 3 – 6.

Do the results count towards anything?

- No.
- Children cannot fail them.
- Results get passed on to secondary school, but teacher assessment is more accurate and useful.
- They don’t affect any future options.

What test week will look like:

<u>Monday 13th May</u>
SPaG Paper (45 mins)
Spelling Paper (20 mins)

<u>Tuesday 14th May</u>
Reading Paper (1 hour)

<u>Wednesday 15th May</u>
Maths Arithmetic Paper A (30 mins)
Maths Reasoning Paper B (40 mins)

<u>Thursday 16th May</u>
Maths Reasoning Paper C (40 mins)

All the tests will be in the morning.

Afternoons will be very relaxed!

Maths

Year group coverage in 2023 maths papers

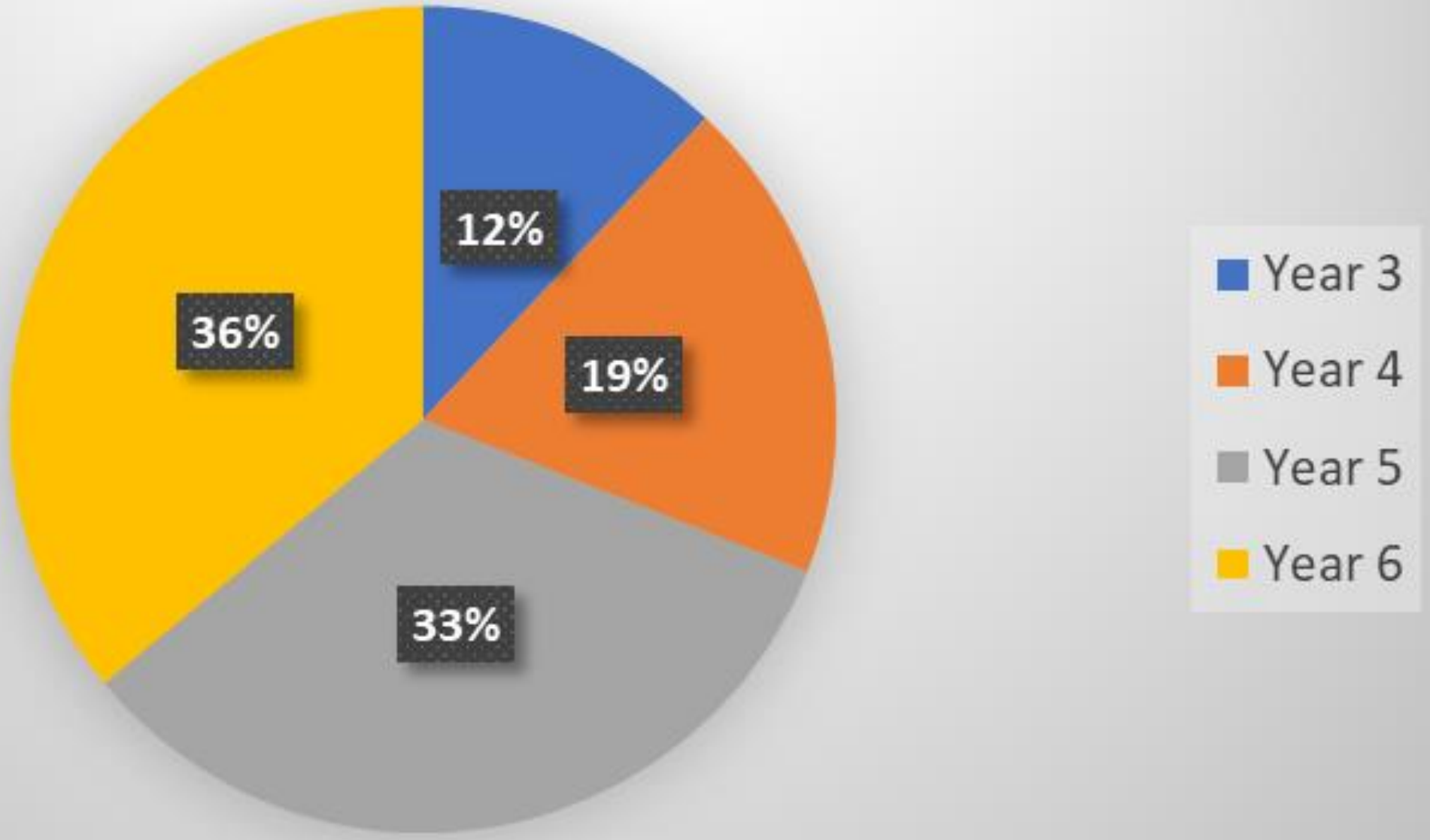

KS2 Maths SATs papers analysis (2023)
Percentage of questions by content domain

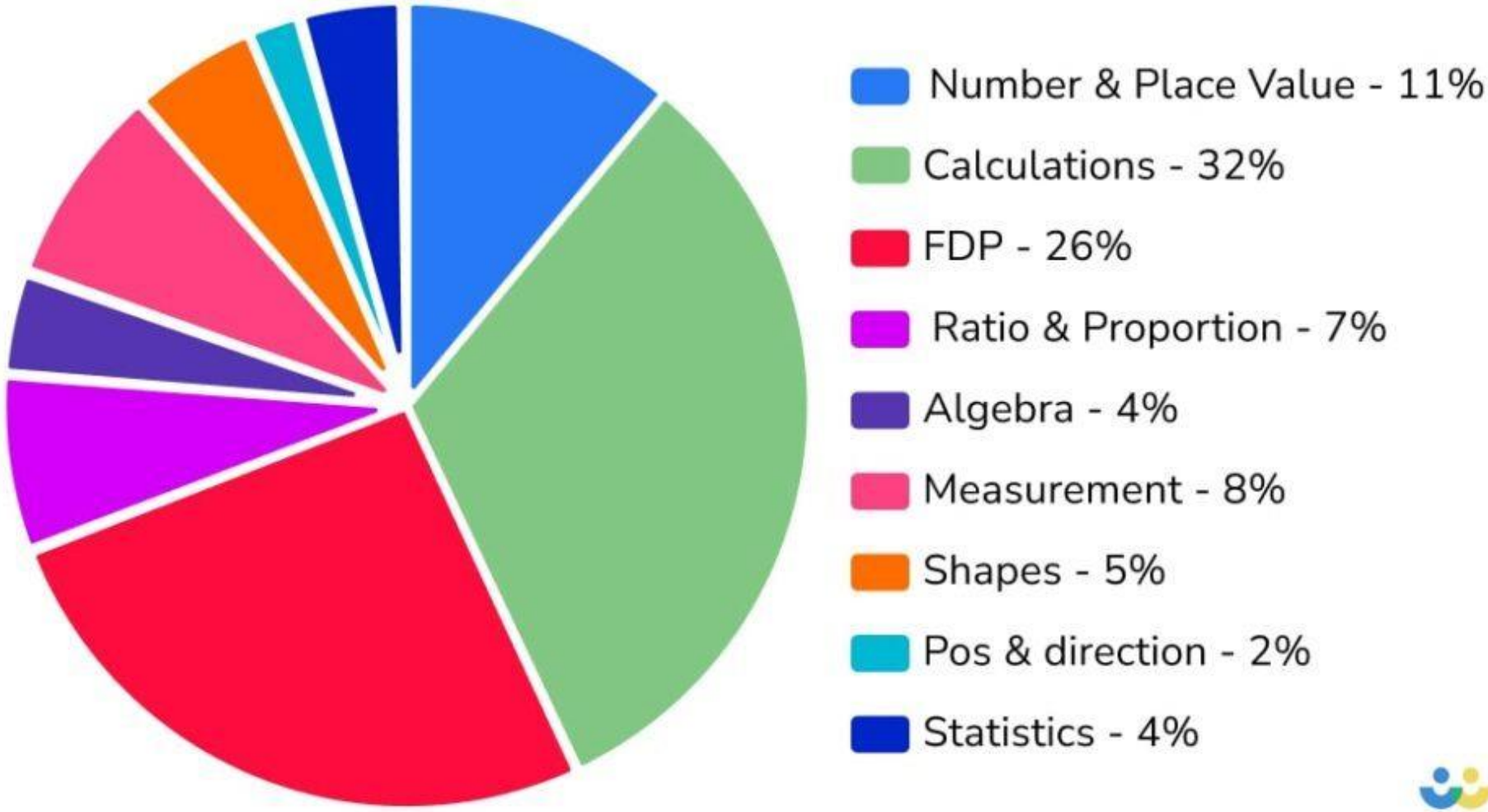

THIRD SPACE LEARNING

Maths – arithmetic paper

* Arithmetic test - 30 mins, 36 questions.
  Include complex calculations with fractions.

* Gets progressively more difficult.

* For complex calculations, marks awarded for choosing and using a correct method, even if an answer is wrong.

$\boxed{} = 10 \times 96$

$\boxed{} = 6{,}138 + 456$

$\frac{2}{3} \times 900 =$

34	$2\frac{5}{6} - \frac{3}{4} =$

35	38% of 750 =

Maths – reasoning papers

- 2 mathematical reasoning tests - 40 mins.
- Word problems that require applying written calculations.
- Drawing accurate shapes, measuring angles, answering questions from graphs.
- Total score out of 110.

5

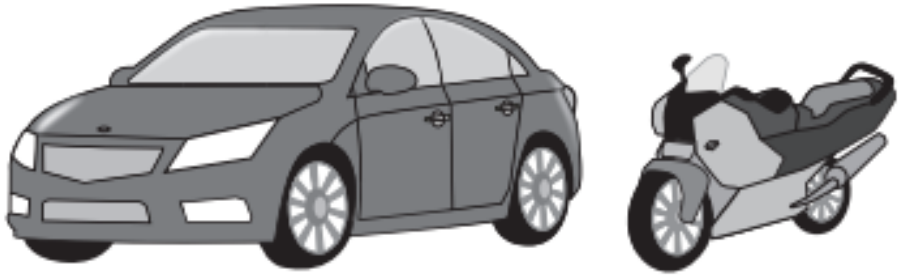

Cars and motorbikes are parked in a street.

car
4 wheels

motorbike
2 wheels

Stefan counts 3 motorbikes and 5 cars.

He counts **28 wheels** altogether.

Explain why Stefan **cannot** be correct.

1 mark

12

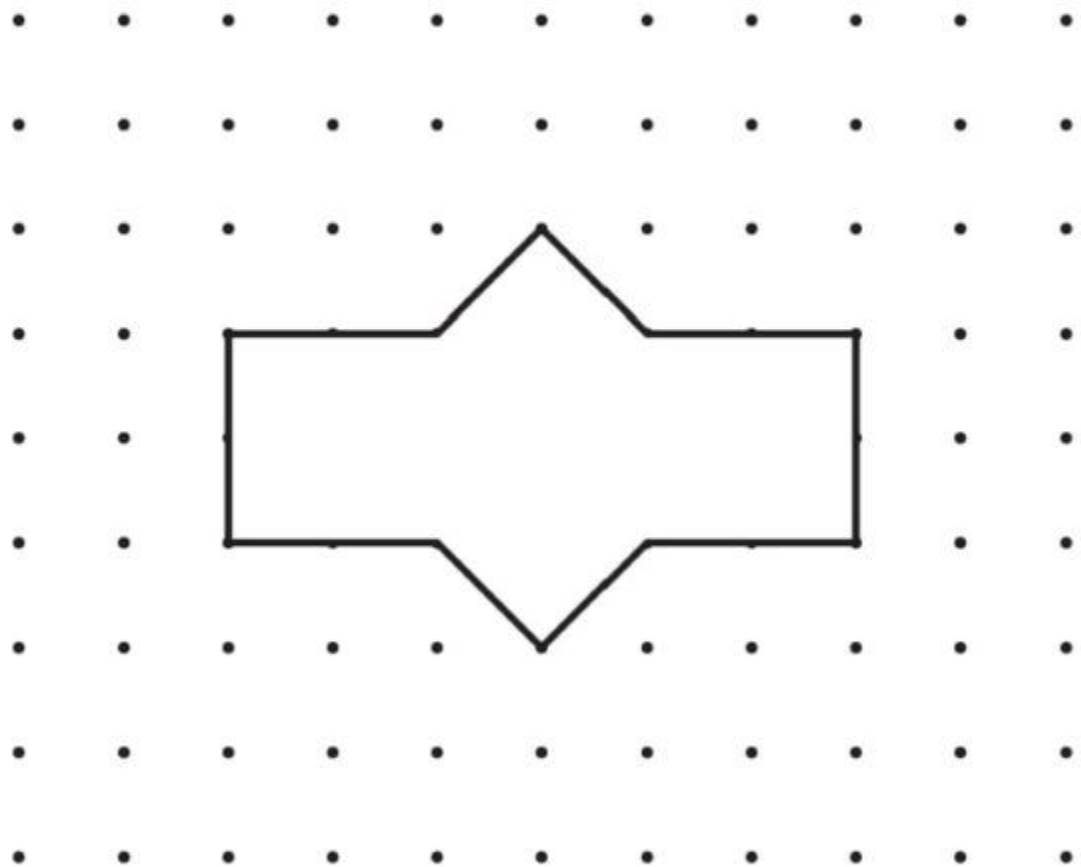

Draw all the lines of symmetry on this shape.

Use a ruler.

1 mark

18 A cinema sells tickets at three different prices.

- $\frac{1}{20}$ of the tickets are price A.
- $\frac{3}{5}$ of the tickets are price B.
- The rest of the tickets are price C.

What fraction of the tickets are price C?

Show your method

3/5 = 12/20

1/20 + 12/20 = 13/20 for Price A and B

So 7/20 are Price C

2 marks

21 There are 25 classes in a school.

Each class has 34 pupils.

62% of all the pupils play a sport after school.

What number of pupils do not play a sport?

Show your method

25 x 34 = 850

62% play a sport so 38% do not.

38% of 850 = 323

pupils

3 marks

Reading

- The children have to answer questions on three separate texts.
- Children are expected to use the text to find evidence (retrieval) – 32% of questions last year.
- Some questions ask for the children to give their opinions and justify it (inference) – 46% of questions last year.
- Some questions ask about the meaning and choice of words – 18% of questions last year.

Retrieval

5 Look at page 4.

What made Priya decide *to take a look* outside the tent?

Tick **one**.

- She heard hedgehog noises. ☐
- She heard Toby coughing. ☐
- She heard the engine stop. ☐
- She heard the noise from the road. ☐

1 mark

14 Look at the first two paragraphs.

Why is Bat Fest held in the summer?

_____

_____

1 mark

Inference

6 Look at the last paragraph on page 4.

How can you tell that the moonlight was very bright?

_____

1 mark

31 Look at page 8.

How can you tell that Innis was familiar with the area?

_____

_____

1 mark

26 What positive messages does Harriet want readers to understand about bats?

Give **two** positive messages, using evidence from the text to support your answer.

An example has been done for you.

Positive message	Evidence
Bats shouldn't be judged by their appearance.	She says even though they might look scary they aren't really.
_____	_____
_____	_____
	_____
_____	_____
_____	_____
	_____

3 marks

Word meaning

17 Look at Harriet's answer beginning: *It's actually very appropriate...*

Find and **copy one** word that is closest in meaning to 'eat'.

_____

1 mark

SPAG (Spelling, Punctuation and Grammar)

- a grammar and punctuation paper requiring short answers, lasting 45 minutes.

- A spelling test of 20 words that lasts for approximately 15 minutes.

- It will have a focus on knowing and applying grammatical terminology and explicit knowledge of precise technical vocabulary.

- Accurate punctuation – commas, question marks, exclamation marks, speech marks, brackets, semi-colons, apostrophes, etc.

Which sentence has been punctuated correctly?

	Tick **one**.
Immediately after, dinner we did the washing up.	☐
Immediately after dinner we did, the washing up.	☐
Immediately after dinner, we did the washing up.	☐
Immediately, after dinner we did the washing up.	☐

- Word classes – adjectives, nouns, verbs, adverbs, prepositions, fronted adverbials, etc

Complete the sentence with an **adjective** formed from the verb create.

The artist was very _____ and produced many original works.

_____

1 mark

20 Insert a **semi-colon** in the correct place in the sentence below.

There are Roman ruins near our village they are being excavated next week.

EXAMPLES OF QUESTIONS THAT WERE MARKED WRONG DUE TO ACCURACY OF PUNCTUATION, ETC.

36 Complete the passage with **adjectives** derived from the nouns in brackets. One has been done for you.

Tia hopes to become a **famous** [fame] sportswoman.

Her athletic [athlete] achievements already include winning races in her home town. She hopes to win National [nation]

What will the test results tell us?

- Children's raw score will be converted to a scaled score between 80-120.

- National standard is a scaled score of 100 (AS).

- Children who get a scaled score below 100 are judged to not be meeting age-expected standard (NS).

- Children who get a scaled score of 110+ are judged to be working at a Greater Depth standard (GDS).

What will the test results tell us?

English Reading	
Raw score	Scaled score
0	No scaled score (N)
1	
2	
3	80
4	80
5	81
6	82
7	83
8	84
9	85
10	86
11	87
12	88
13	89
14	90
15	90
16	91

English Reading	
Raw score	Scaled score
17	92
18	93
19	93
20	94
21	95
22	96
23	96
24	97
25	98
26	98
27	99
28	100
29	101
30	101
31	102
32	103
33	104

English Reading	
Raw score	Scaled score
34	105
35	106
36	107
37	107
38	108
39	109
40	110
41	112
42	113
43	114
44	115
45	117
46	118
47	120
48	120
49	120
50	120

What results will be shared?

ENGLISH	
Targets and Tests Results	
Grammar, Punctuation And Spelling Outcome	Not Achieved Standard
Grammar, Punctuation And Spelling Scaled Score	99
Reading Outcome	Achieved Standard
Reading Scaled Score	113
Teacher Assessment Results	
Writing	Working At The Expected Standard

MATHEMATICS	
Targets and Tests Results	
Mathematics Outcome	Achieved Standard
Mathematics, Scaled Score	108

SCIENCE	
Teacher Assessment Results	
Science	Working At The Expected Standard

Is there any support available in the tests?

- 4 types of support:
  Additional time
  Scribe
  Reader
  Prompter

- Additional time is only given for children on an EHCP <u>or</u> 'if pupils have difficulty processing information'

Is there any support available in the tests?

Additional time
'require additional time under test conditions to properly demonstrate their knowledge and understanding; this may include pupils who are unable to work at the same speed as their peers due to a specific need'

Reader
'these pupils will have a reading age that is considerably lower than their actual age.'

Scribe
use of a scribe reflects normal classroom practice.

Prompter
A pupil who is unable to focus independently, or who loses concentration easily, may be supported by someone known to them who can keep them on task.

How are we preparing the children?

- Covering the curriculum
- No pressure about the tests.
- Half-termly test week to practise and get used to test papers.

- The tests on week beg. 11th March 2024 will replicate SATs week, including levels of support and location.

- These results and levels of support will be shared with you at parents evening.

How can you support your child?

- Continue with regular reading. Practise locating information quickly in a text.
- Times table practice.
- Practise weekly spellings and revisit previous ones regularly.
- SATs Buster books

How can you support your child in test week?

- The reality that SATs are just one week of your child's life.
- Ensure your child is in school on time.
- Ensure your child has had a good sleep, away from night time technology.
- Ensure your child has had a hearty breakfast.
- Additional snacks for break
- Doing your best is good enough.